SET NO. 2

Exam ID | | | | | | |

Candidates must write the set No. on the title page of the OMR Sheet

DAV PUBLIC SCHOOLS, ODISHA ZONE-I
PA-II EXAMINATION, 2021-22

- **Check that this question paper contains 7 printed pages.**
- **Set number given on the right hand side of the question paper should be written on the OMR SHEET by the candidate.**
- **Check that this question paper contains 50 questions**

CLASS - X
SUB : MATHEMATICS (BASIC)-241

Time Allowed : 90 Minutes **Maximum Marks: 40**

General Instructions:

1. *The Question paper contains three parts A,B and C.*
2. *Section A consist of 20 questions of 1 mark each. Any 16 questions are to be attempted.*
3. *Section B consist of 20 questions of 1 mark each. Any 16 questions are to be attempted.*
4. *Section C consists of 10 questions based on two case studies. Attempt any 8 questions.*
5. *There is no negative marking.*

SECTION A

Section A consists of 20 questions of 1 mark each. Any 16 questions are to be attempted. The first attempted 16 questions would be evaluated.)

Q1 **The HCF of 135 and 225 is** **1**

(A)15 (B) 75 (C) 45 (D) 5

Q2 **The pair of equations y=0 and y= -7 has** **1**

(A) One Solution (B) Two Solutions

(C) Infinitely many solutions (D) No solutions.

Q3 **If$\Delta ABC \sim \Delta DEF \frac{ar(\Delta ABC)}{ar(\Delta DEF)} = \frac{9}{25}$,BC=21cm, then EF is equal to** **1**

(A) 9cm (B) 6cm (C) 35 (D) 25

Q4 **The ratio of areas of two similar triangles is equal to** **1**

(A) ratio of their corresponding sides

(B) ratio of their corresponding altitudes

(C) ratio of square of their corresponding sides

(D) ratio of their perimeter

Q5 **A dice is thrown once, the probability of getting a prime number is** **1**

(A) $\frac{2}{3}$ (B) $\frac{1}{3}$ (C) $\frac{1}{2}$ (D) $\frac{1}{6}$

Q6 **If D, E and F are mid points of sides BC, CA, AB respectively of $\Delta\, ABC$, then the ratio of the areas of triangle DEF and ABC is** **1**

(A) 2:3 (B) 1:4 (C) 1:2 (D) 4:5

Q7 **The value of the expression $\frac{sin60^0}{cos30^0}$ is** **1**

(A) $\frac{\sqrt{3}}{2}$ (B) $\frac{1}{2}$ (C) 1 (D) 2

Q8 **The product of two numbers is 320 and their LCM is 80. The HCF of the number is** **1**

(A) 8 (B) 4 (C) 16 (D) 10

Q9 **The value of k for which the system of linear equations 4x+5y=3 and kx+15y=9 has infinitely many solutions is** **1**

(A) k=3 (B) 4 (C) k=12 (D) k=8

Q10 **The mid-point of the line segment joining the points A(-2,8) and B(-6,-4) is** **1**

(A) (-4,-6) (B) (2,6) (C) (-4,2) (D) (4,2)

Q11 **The decimal expansion of the rational number $\frac{14587}{1250}$will terminate after:** **1**

(A) One decimal place (B) Two decimal places

(C) Three decimal places (D) Four decimal places

Q12 **The sum of the exponents of prime factors in the prime factorisation of 196 is** **1**

(A) 3 (B) 4 (C) 5 (D) 2

Q13 **If 4tanx=3, then $\frac{cosx+sinx}{cosx-sinx}$ is equal to** **1**

(A) 7 (B) $\frac{1}{7}$ (C) -7 (D) $-\frac{1}{7}$

Q14 **If sin$\theta = \frac{7}{\sqrt{85}}$ then find tanθ** **1**

(A) $\frac{2}{7}$ (B) $\frac{3}{7}$ (C) $\frac{7}{6}$ (D) $\frac{6}{7}$

Q15 **The diameter of a wheel is 1m. The number of revolutions it will make to travel a distance of 22km will be** **1**

(A) 2,800 (B) 4,000 (C) 5,500 (D) 7,000

Q16

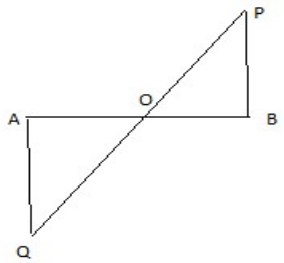

QA and PB are perpendicular on AB, if AO=10cm, BO=6cm and PB=9cm, then measure of AQ(see figure) is **1**

(A) 15cm (B) 25cm (C)10cm (D) None

Q17 **If in a triangle ABC and DEF , $\frac{AB}{DE} = \frac{BC}{FD}$, then they will be similar when** **1**

(A) $\angle B = \angle E$ (B) $\angle A = \angle D$

(C) $\angle B = \angle D$ (D) $\angle A = \angle F$

Q18 **If x= acosθ and y=bsinθ, then the value of $b^2x^2+a^2y^2$ is** **1**

(A)a^2+b^2 (B)$\frac{a^2}{b^2}$ (C) a^2b^2 (D)none of these

Q19 **If 7x+9y=42 and 9x+7y=22, then x + y is** : **1**

(A)1 (B)2 (C) 3 (D) 4

Q20 **The probability of a sure event is :** **1**

(A) 0 (B)1 (C)-1 (D)2

SECTION – B

Section B consists of 20 questions of 1 mark each. Any 16 questions are to be attempted. The first attempted 16 questions would be evaluated.)

Q21 **The line 3x+4y=12 meets x-axis at**: **1**

(A) (3,0) (B) (0,3) (C) (4,0) (D) (0,4)

Q22 **Three bulbs red, green and yellow flash at intervals of 80 seconds, 90 seconds and 110 seconds . All three flash together at 8:00am. At what time will the three bulbs flash altogether again?** **1**

(A) 8:12am (B) 9:12 am (C)10:12am (D)11:12am

Q23 **If cotA=$\frac{12}{5}$, then the value of (sinA + cosA) × cosec A is** : **1**

(A) $\frac{13}{5}$ (B)$\frac{17}{5}$ (C) $\frac{14}{5}$ (D) 1

Q24 **The pair of equations x+2y+5=0 and -3x-6y+1=0 have:** **1**

(A) a unique solution (B) exactly two solutions

(C)infinitely many solutions (D) No solution

Q25 **The largest number which divides 70 and 125 ,leaving remainders 5 and 8 ,respectively, is:** **1**

(A) 13 (B)65 (C) 875 (D)1750

Q26 **A box contains 90 discs, numbered from 1 to 90. If one disc is drawn at random from the box, the probability that it bears a prime number less than 23 is** **1**

(A)$\frac{7}{90}$ (B) $\frac{1}{9}$(C) $\frac{4}{45}$ (D) $\frac{9}{89}$

Q27 **A card is drawn from a well-shuffled deck of 52 cards .The Probability that the card will not be an ace is** **1**

(A)$\frac{1}{13}$ (B)$\frac{1}{4}$(C) $\frac{12}{13}$ (D) $\frac{3}{4}$

Q28 **If one card is drawn from a deck of 52 cards, then the probability of getting black king is:** **1**

(A) $\frac{1}{26}$ (B) $\frac{1}{52}$ (C) $\frac{1}{13}$ (D) $\frac{3}{52}$

Q29 **If the ratio of the circumference of two circles is 3:1, then the ratio of their areas is** :

(A) 1:9 (B) 9:1 (C) 3:1 (D) 1:3 **1**

Q30

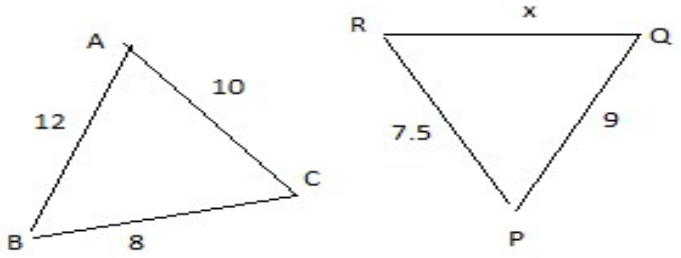

If $\Delta ABC \sim \Delta PQR$,then x is equal to

1

(A) $\frac{8}{3}$ (B) 6 (C) 4 (D) $\frac{16}{3}$

Q31 **The area of the square that can be inscribed in a circle of radius 8cm is:** **1**

(A) 256cm^2 (B) 128 cm^2 (C) $64\sqrt{2}$ cm^2 (D) 64cm^2

Q32 **The expression $\sec^4\theta - sec^2\theta$ is equal to** **1**

(A)$\tan^2\theta - tan^4\theta$ (B) -$\tan^4\theta - tan^2\theta$

(C) $\tan^2\theta + tan^4\theta$ (D) $\tan^4\theta - tan^2\theta$

Q33 **The decimal expression of $\frac{63}{72\times175}$ is** **1**

(A) terminating (B)non-terminating

(C) Non-terminating and repeating (D)none of these

Q34 **In an equilateral triangle ABC, if AD$\perp$ BC, then** **1**

(A) $3AB^2=2AD^2$ (B) $3AB^2=4AD^2$

(C) $4AB^2=3AD^2$ (D) $2AB^2=3AD^2$

Q35 **The ratio in which the line segment joining the points (-3,5) and (4,-9) is divided by (2,-5) is** **1**

(A) 2:3 (B) 5:2 (C) 2:5 (D) 3:2

Q36

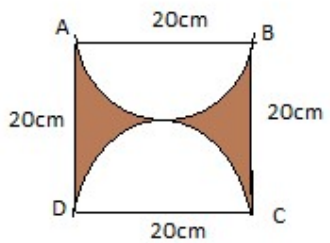

The area of the shaded region in the adjoining figure is **1**

(A) $\frac{700}{6}$ cm^2 (B) $\frac{600}{7}$ cm^2 (C) $\frac{1300}{6}$ cm^2 (D)$\frac{1300}{7}$ cm^2

Q37

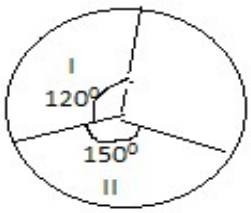

The ratio of the areas of sector I and sector II is **1**

(A) 5:2 (B) 3:5 (C) 5:3 (D) 4:5

Q38 **If one zero of $2x^2-3x+k$ is reciprocal to the other, then the value of k is :**

(A) 2 (B) $-\frac{2}{3}$ (C)$-\frac{3}{2}$ (D) -3

Q39 **The circumference of a circle is 22cm. The area of its quadrant is** : **1**

(A))$\frac{77}{2}cm^2$ (B) $\frac{77}{4}cm^2$ (C)) $\frac{77}{8}cm^2$ (D)) $\frac{77}{16}cm^2$

Q40 **4 chairs and 3 tables cost Rs.2100 and 5 chairs and 2tables cost Rs. 1750, then the cost of a chair and a table is**: **1**

(A) Rs.990 (B) Rs.550 (C) Rs.650 (D)Rs.750

SECTION C

(Section C consists of 10 questions of 1 mark each. Any 8 questions are to be attempted. The first attempted 4 questions each would be evaluated in Case Study 1 & 2)

CASE STUDY BASED QUESTIONS:

Q41- Q45 are based on case Study -1

CASE STUDY -1

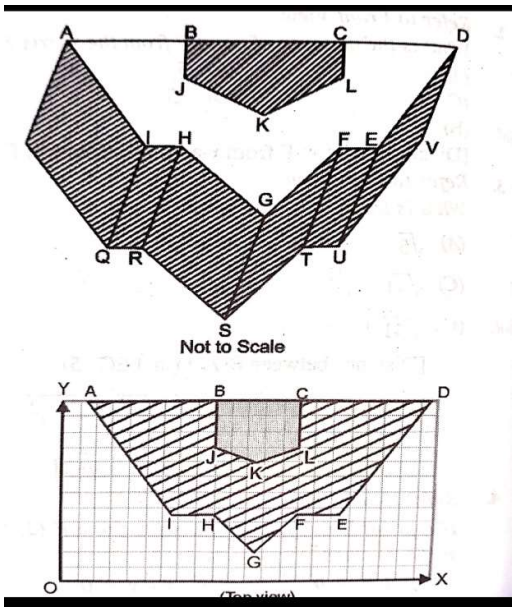

The diagram show the plan for a sun room. It will be built onto the wall of a house

Observe the above and answer the following questions:

Q41 **Find the mid-point of the segment joining the points J(9,9) and L(14,9)** **1**

(A) $(\frac{15}{2},\frac{9}{2})$ (B) (11,9) (C) $(\frac{23}{2},9)$ (D) $(\frac{5}{2},0)$

Q42 **What is the distance between A $(\frac{3}{2},12)$ *and* D $\left(\frac{43}{2},12\right)$?** **1**

(A)20 (B)40 (C)15 (D) 10

Q43 **Find the distance of point G from the x-axis.** **1**

(A)0 (B)1 (C) 3 (D)2

Q44 **Find the coordinate of the point which divides the line segment joining the points A and I in the ratio 2:3 internally.** **1**

(A) (3,7) (B) $(\frac{7}{2},9)$ (C)(2,3) (D) (7,18)

Q45 **If a point (x,y) is equidistant from H(9, $\frac{9}{2}$) and F(14, $\frac{9}{2}$) ,** **1**

(A) x+y=9 (B) x - y=23 (C) 2x - 23=0 (D) x+23=0

Q46-Q50 are based on Case Study -2

CASE STUDY -2

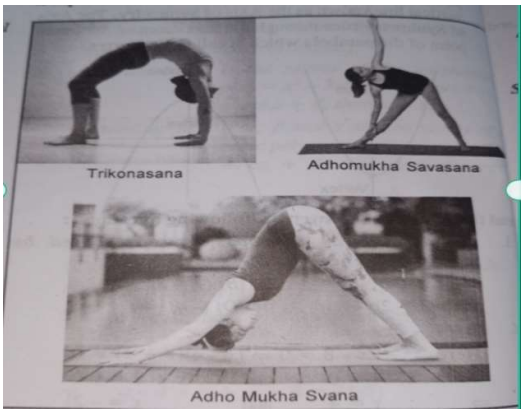

An Asana is a body posture, originally and still a general term for a sitting meditation pose and later extended in hatha yoga and modern yoga as exercise, to any type of pose or position , adding reclining, standing, inverted, twisting and balancing Poses. In the figure, one can observe that poses can be related to representation of quadratic polynomial.

.

Observe the above and answer the following questions.

Q46 **The shapeof the poses shown is:** **1**

(A) Spiral (B) Ellipse (C)Linear (D) Parabola

Q47 **The graph of parabola ax^2+bx+c, $a \neq 0$ *opens* downwards ,if** **1**

(A) $a \geq 0$(B) a=0

(C)$a < 0$(D) > 0

Q48

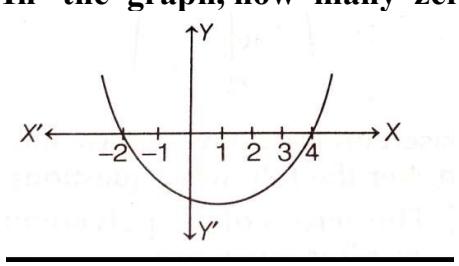

In the graph, how many zeroes are there for the polynomial? **1**

(A) 0 **(B) 1** **(C)2** **(D) 3**

Q49 **The two zeroes in the above shown graph are** : **1**

(A) 2,4 (B)-2,4 (C) -8,4 (D) 2,-8

Q50 **The zeroes of the quadratic polynomial $x^2 - x - 12$ are:**

(A) 3,4 (B) 3, −4 (C)−3,4 (D) −3, −4 **1**